



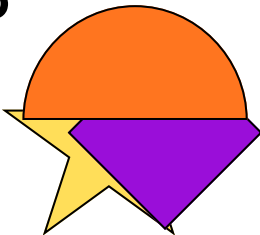




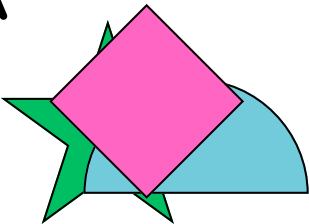
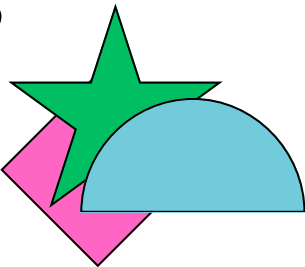


①から順に形を上<sup>じゅん</sup>に置<sup>かたち</sup>いたとき、最後<sup>うへ</sup>はどのよう<sup>お</sup>な形<sup>さいご</sup>になっているか、下<sup>かたち</sup>の選択<sup>した</sup>肢<sup>せんたくし</sup>から選<sup>えら</sup>びましょ<sup>う</sup>う。

①		②		③	
	→		→		
A				B	
			C		

①		②		③	
	→		→		
A				B	
			C	